Comprehension questions

PROBLEM 2.1.

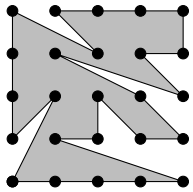

What's the area of this:

PROBLEM 2.2.

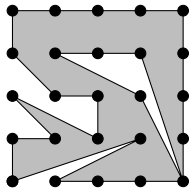

What's the area of this:

PROBLEM 2.3.

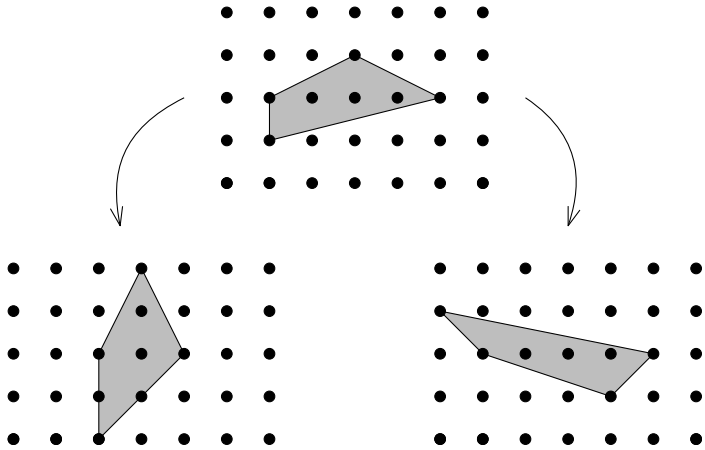

One of the two arrows signals an integer affine transformation. Which one?

MIT OpenCourseWare
https://ocw.mit.edu

18.900 Geometry and Topology in the Plane
Spring 2023

For information about citing these materials or our Terms of Use, visit: https://ocw.mit.edu/terms.